Name: _____

Forces and motion

Magnets

Possible marks 3

1 Which parts of a magnet are called poles? Ring the right answer.

the sides *the ends* *the edges*

Q1 ☐ 1 mark

2 Tick the magnets that will move towards each other.

N S — north to south ☐	N N — north to north ☐
S S — south to south ☐	S N — south to north ☐

Q2 ☐ 1 mark

3

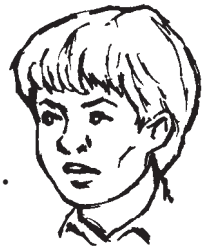

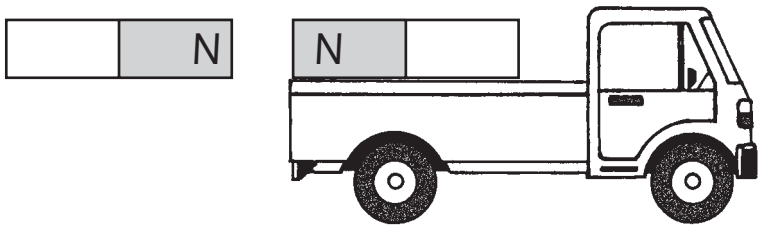

John put a bar magnet on his toy lorry.
He then held another bar magnet at the back of the lorry.

Draw an arrow above the toy lorry to show which way it moves when the magnet is put behind it.

Q3 ☐ 1 mark

Total ☐

Copyright © 2006 Tests for Basic Science Unit 3 Book A
Learning Materials Ltd, Wolverhampton, WV2 2BX

Permission is given to the purchasing school only to photocopy this page. This material is not copyright free.

Name: _____

Forces and motion

Magnets

Possible marks 3

1

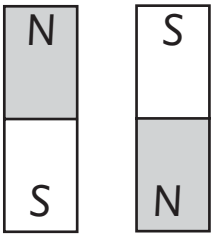

Underline the two things that can happen when the ends of two bar magnets are put together.

They can push each other away.

They can change colour.

They can get warmer.

They can come together.

Q1 ☐ 1 mark

2 *Lisa puts four magnets on a table in the way shown below.*

What do you think will happen?
Write either attract or repel in the box next to each drawing.

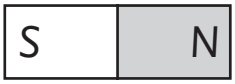

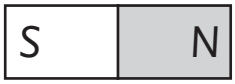

☐

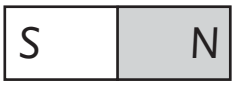

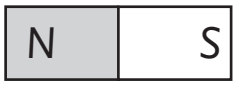

☐

Q2 ☐ 1 mark

3

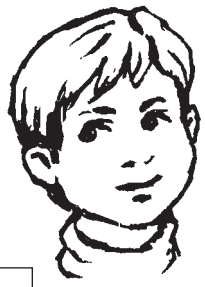

Magnets have a hidden force.
Where is the force strongest?
Tick one box.

at the centre ☐ *at the edges* ☐

at the poles ☐ *at the sides* ☐

Q3 ☐ 1 mark

Total ☐

Copyright © 2006 Tests for Basic Science Unit 3 Book B
Learning Materials Ltd, Wolverhampton, WV2 2BX

Permission is given to the purchasing school only to photocopy this page. This material is not copyright free.

Name: _____

Forces and motion

Magnets

Possible marks 4

1 a) Label the poles for each pair of magnets. Write N for north or S for south.

A 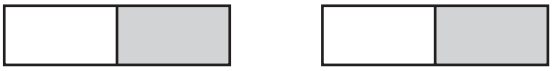

B 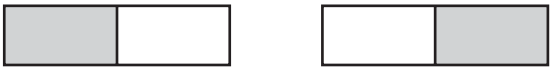

b) Are the magnets in drawing A attracting or repelling each other?

_____

c) Are the magnets in drawing B attracting or repelling each other?

_____

Q1 ☐ 1 mark

2 Complete this sentence by choosing words from the box.

The _____ of a magnet is strongest at the _____.

poles	colour	sides	force	length

Q2 ☐ 1 mark

3

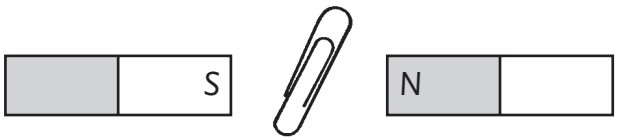

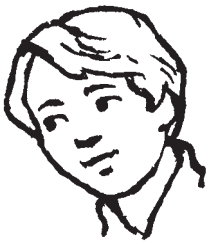

Ed puts a steel paper clip between two magnets.

Draw two arrows from the paper clip to show the pull from the magnets.

Q3 ☐ 1 mark

4 Write true or false after reading the sentence below.

Magnets have invisible forces all around them. _____

Q4 ☐ 1 mark

Total ☐

Copyright © 2006 Tests for Basic Science Unit 3 Book C
Learning Materials Ltd, Wolverhampton, WV2 2BX

Permission is given to the purchasing school only to photocopy this page. This material is not copyright free.