Adding Aliens

Book 1

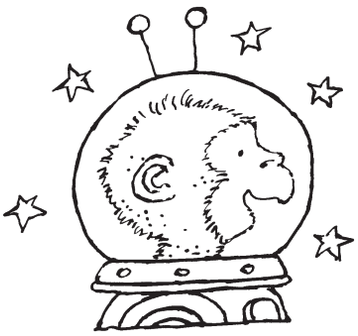

Find the answers from the box below for each alien.

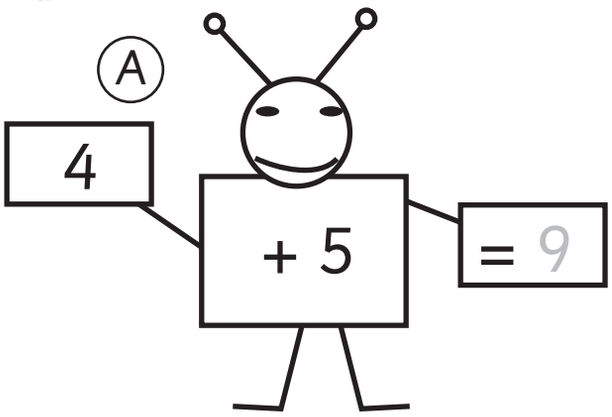

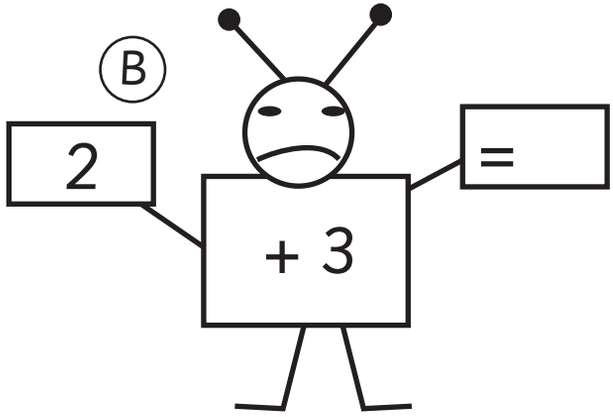

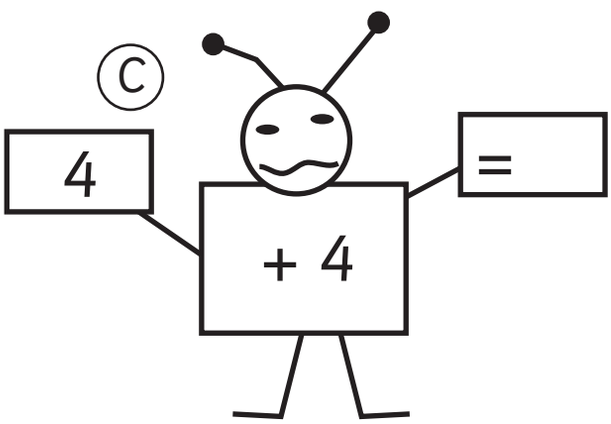

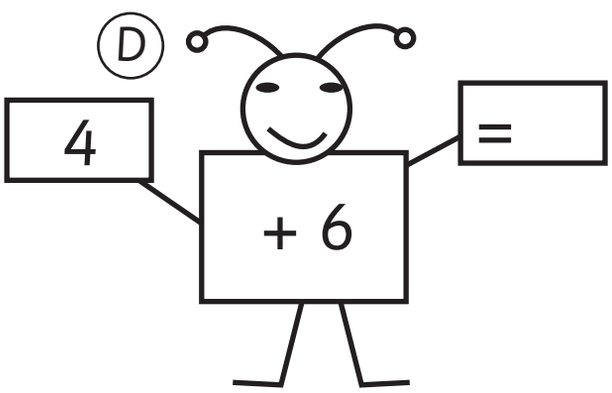

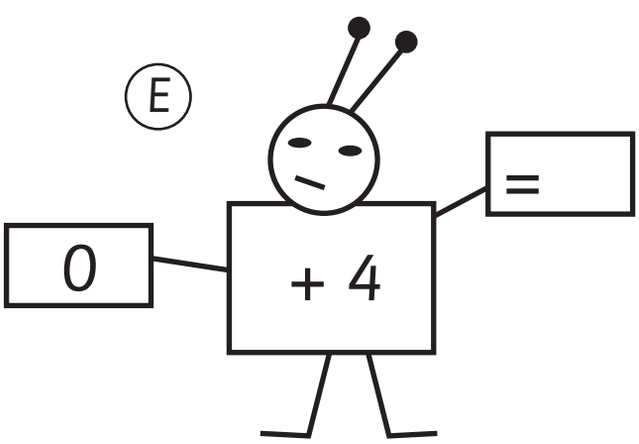

4 8 5 9 10

Put a circle round the alien with the biggest answer.

Put a square round the alien with the smallest answer

Copyright © 2012 Maths Curriculum Puzzles
Learning Materials Ltd, Wolverhampton, WV2 2BX

Permission is given to the purchasing school only to copy this page. This material is not copyright free.

The Go-Kart Race

Book 2

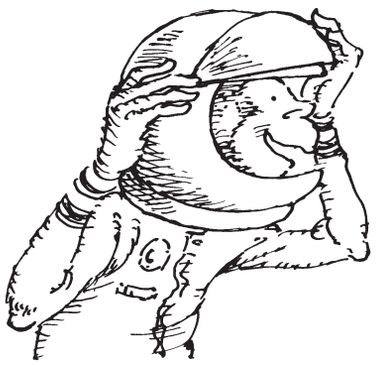

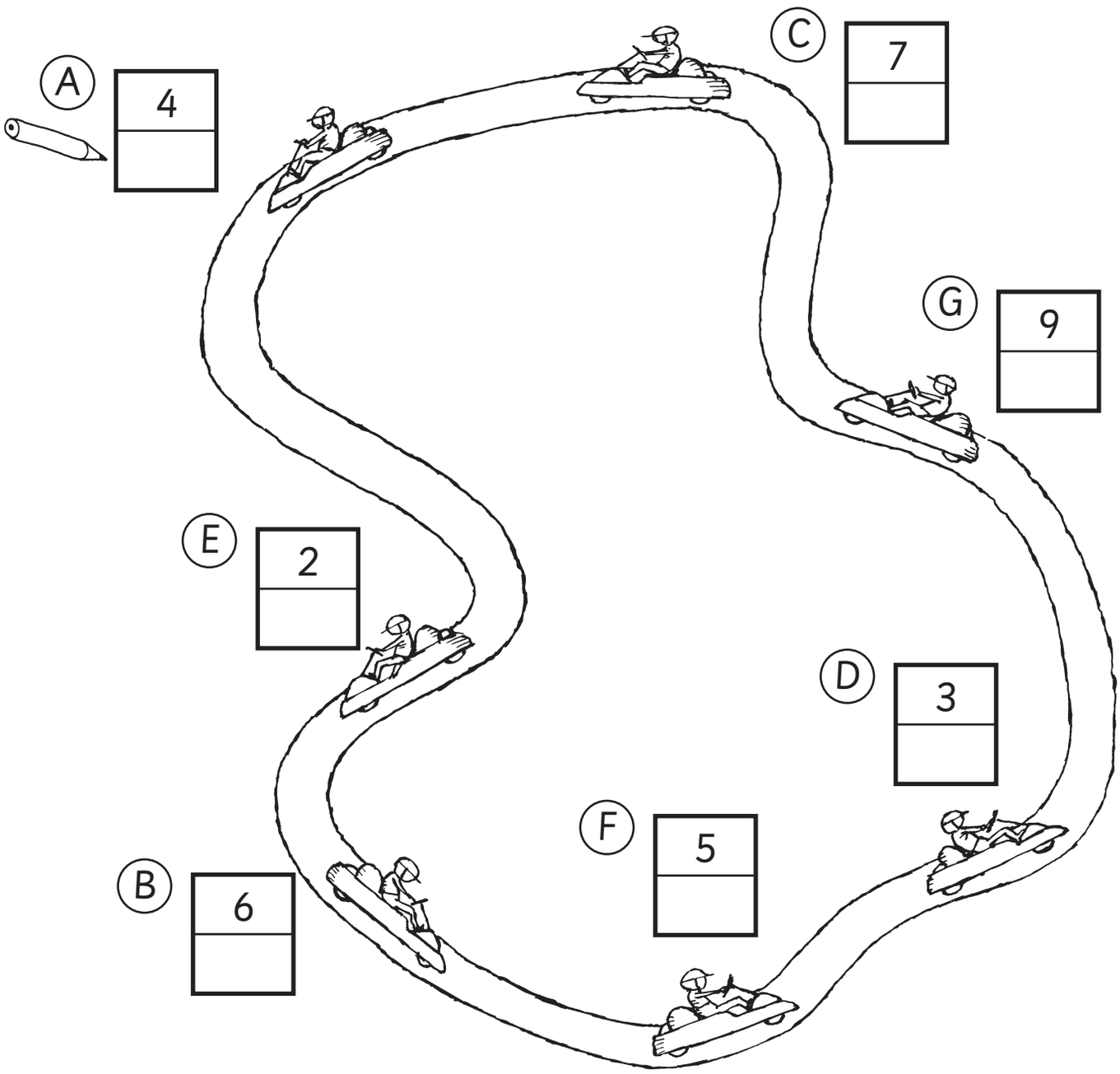

The go-karts have to complete 10 laps. The number by each go-kart shows how many laps it has already done. Write in the spaces how many laps each go-kart has still to do.

Colour the car that has the fewest laps still to do, green.

Colour the car that has the most laps to do, red.

Copyright © 2012 Maths Curriculum Puzzles Learning Materials Ltd, Wolverhampton, WV2 2BX

Permission is given to the purchasing school only to copy this page. This material is not copyright free.

Whose Sweets?

Book 3

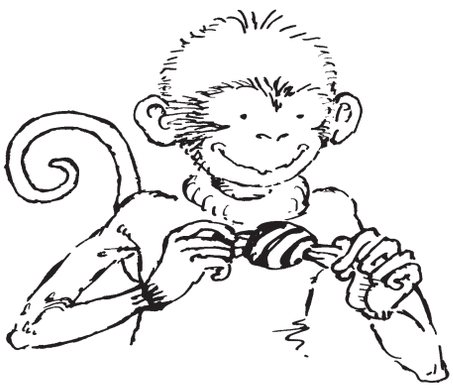

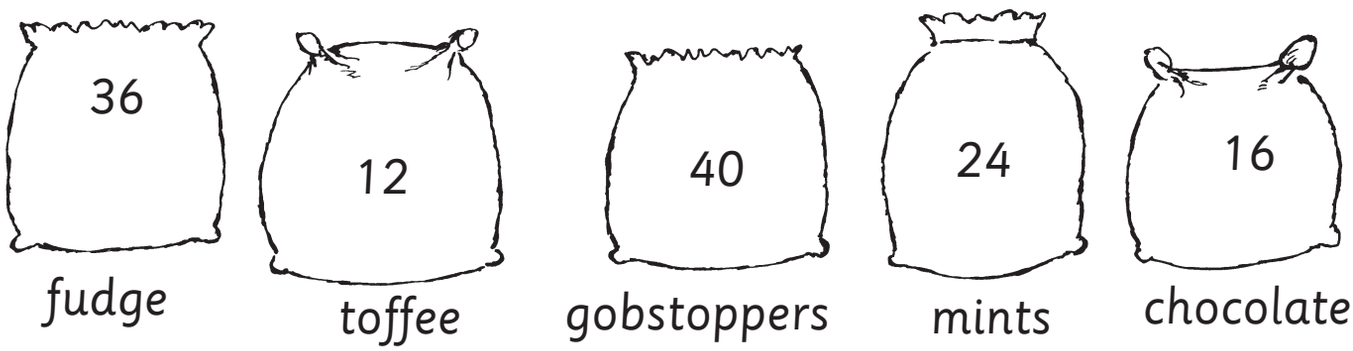

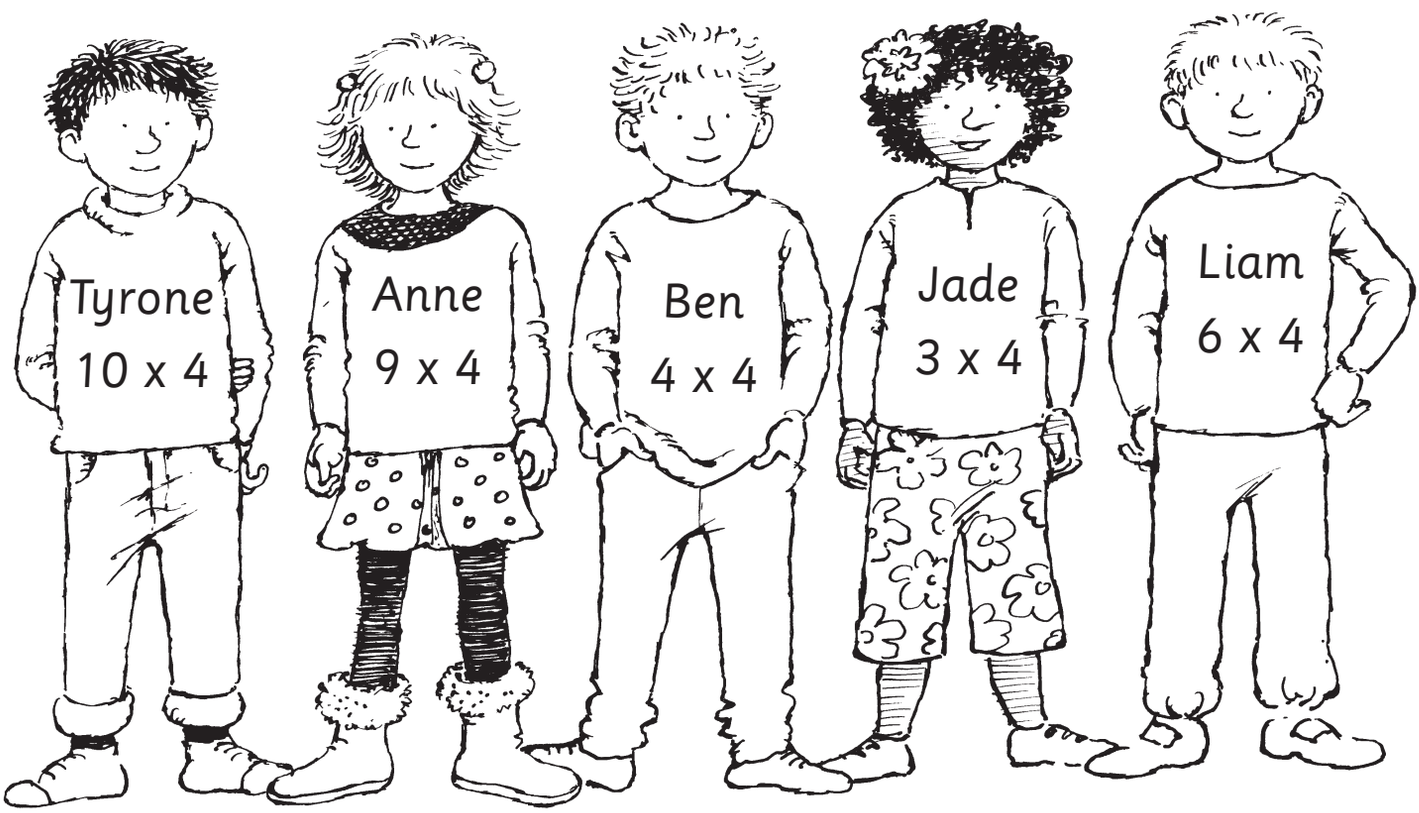

Tyrone, Anne, Ben, Jade and Liam have bought some sweets. Work out the sums and join each owner to the right bag.

1. Who bought fudge? _____
2. Who bought gobstoppers? _____
3. Who bought chocolate? _____

Copyright © 2012 Maths Curriculum Puzzles Learning Materials Ltd, Wolverhampton, WV2 2BX

Permission is given to the purchasing school only to copy this page. This material is not copyright free.

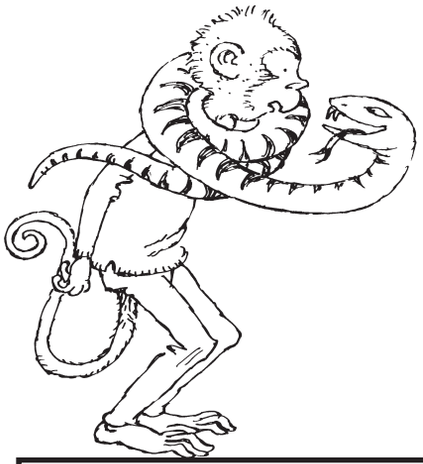

Zoo Clues

Book 4

Work out the sums to find out where each animal lives in the zoo. Draw the right animal in the right place.

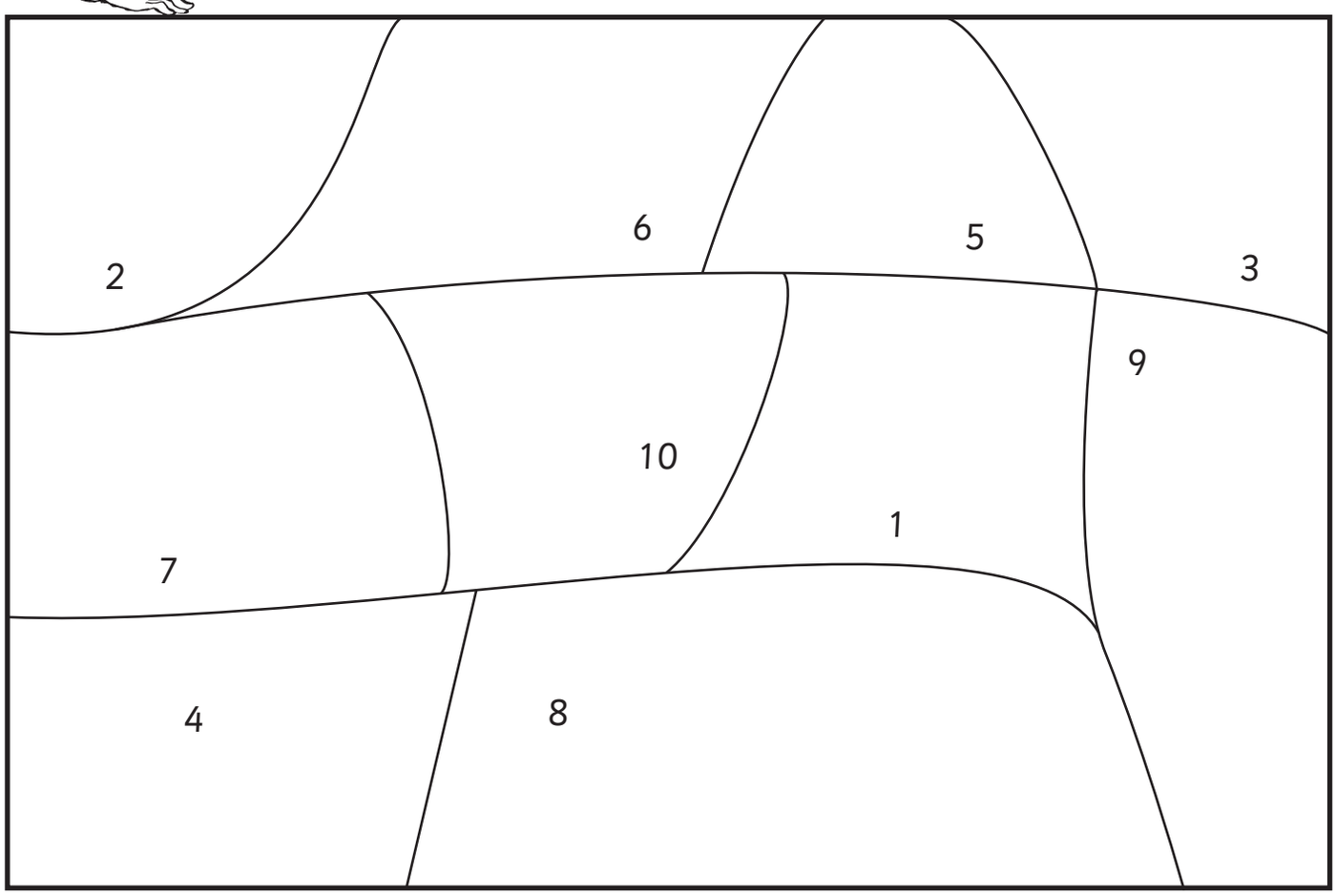

30 ÷ 3

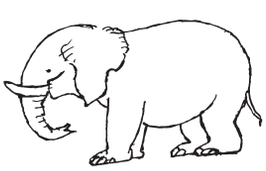

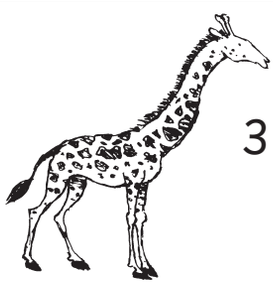

3 ÷ 3

27 ÷ 3

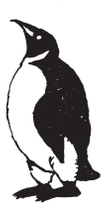

9 ÷ 3

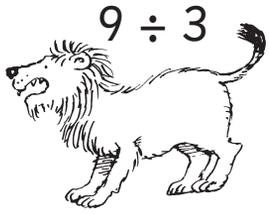

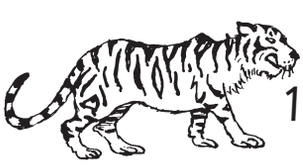

18 ÷ 3

6 ÷ 3

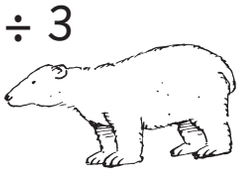

12 ÷ 3

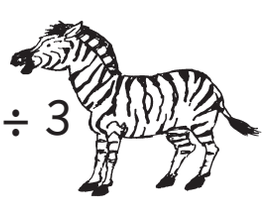

15 ÷ 3

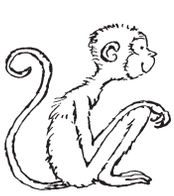

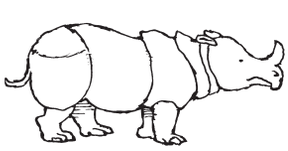

24 ÷ 3

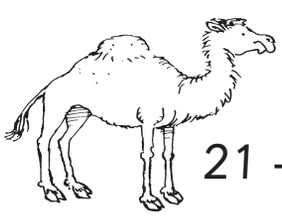

21 ÷ 3

Copyright © 2012 Maths Curriculum Puzzles
Learning Materials Ltd, Wolverhampton, WV2 2BX

Permission is given to the purchasing school only to copy this page. This material is not copyright free.

The Flag Puzzle

Book 5

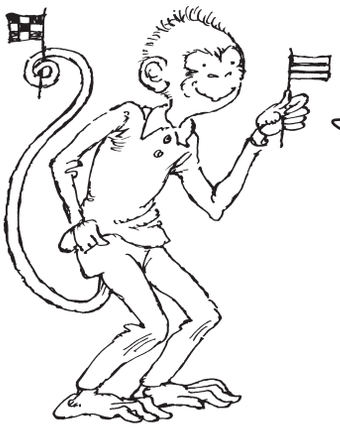

Work out the sums. Then draw the right flag on each ship's mast.

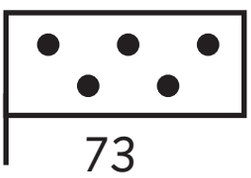

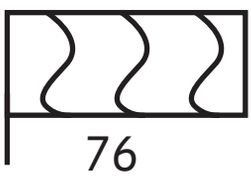

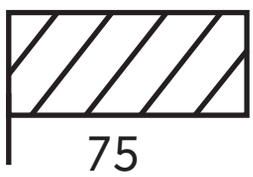

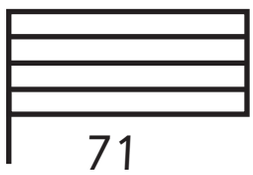

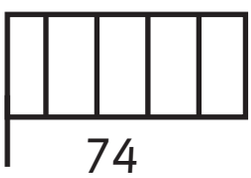

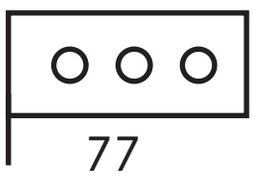

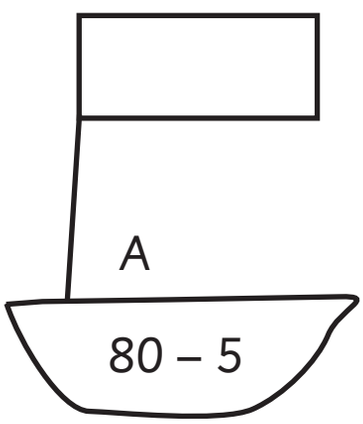

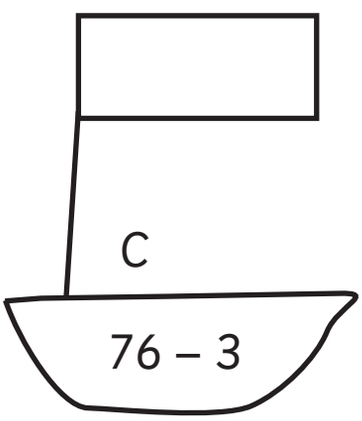

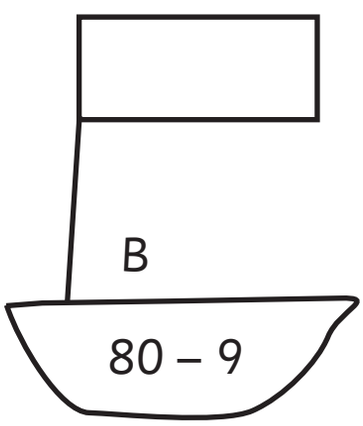

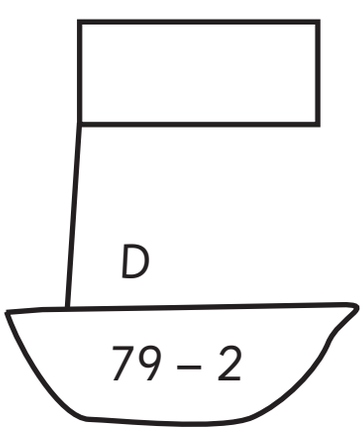

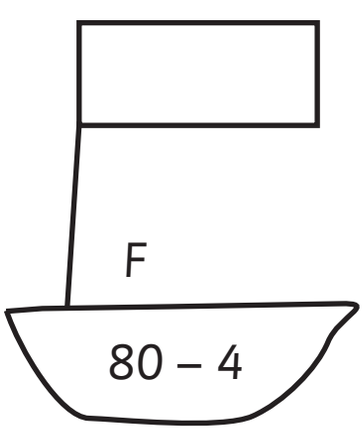

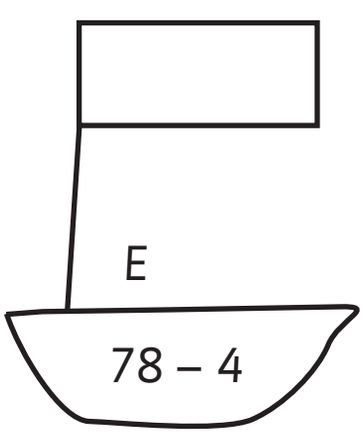

Copyright © 2012 Maths Curriculum Puzzles
Learning Materials Ltd, Wolverhampton, WV2 2BX

Permission is given to the purchasing school only to copy this page. This material is not copyright free.

The Big Sweet Share Out

Book 6

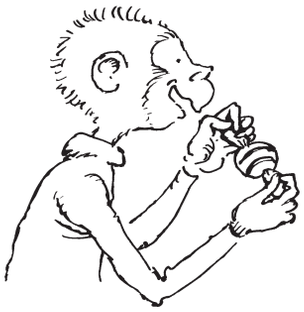

Work out how many sweets each alien would have. Write your answer in the spaces.

1.

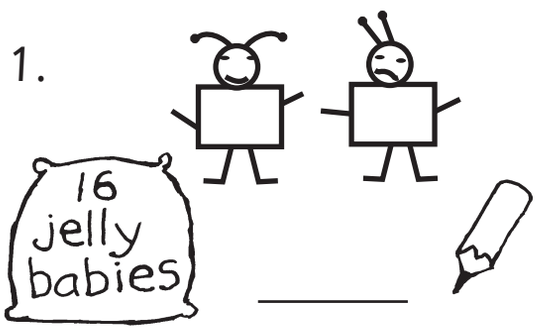

_____

2.

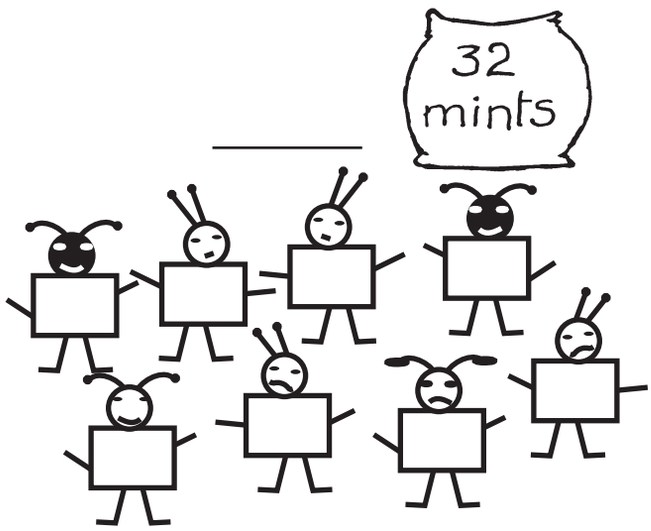

_____

3.

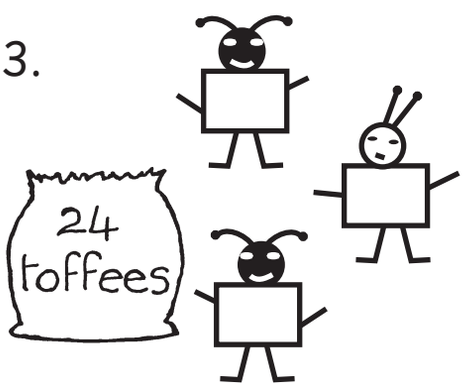

_____

4.

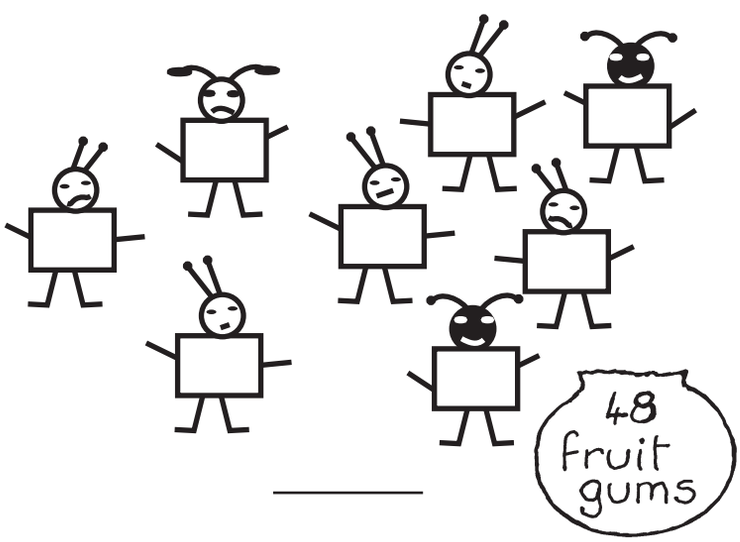

_____

5.

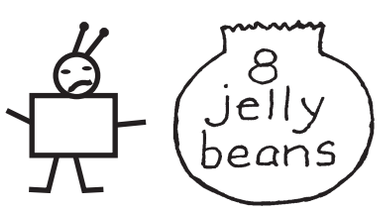

_____

6.

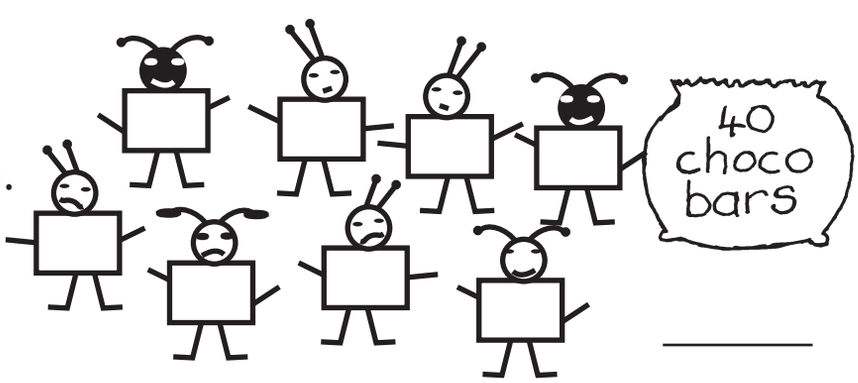

_____

Copyright © 2012 Maths Curriculum Puzzles Learning Materials Ltd, Wolverhampton, WV2 2BX

Permission is given to the purchasing school only to copy this page. This material is not copyright free.